# Number Bonds of 20

Can you find the missing number bond to make 20?

5

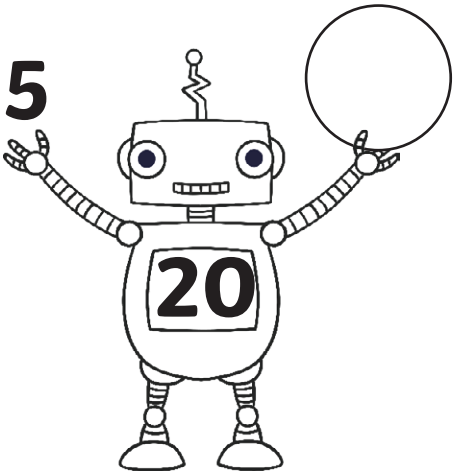


13

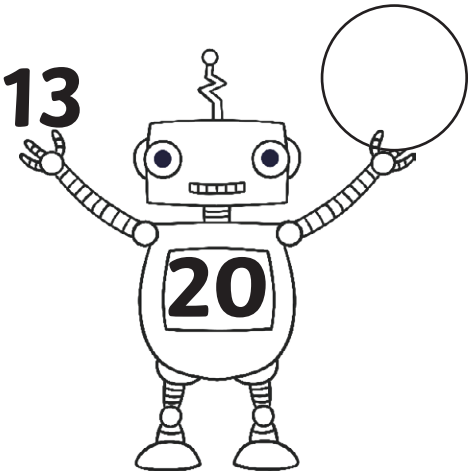


10

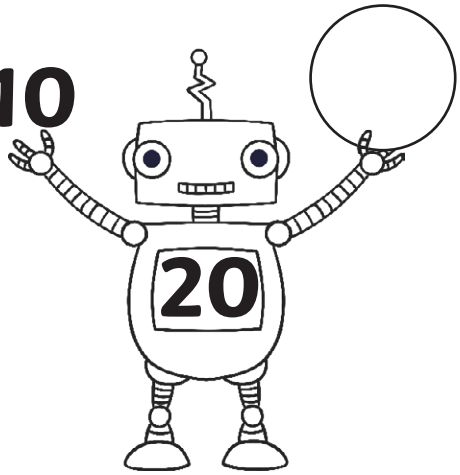


14

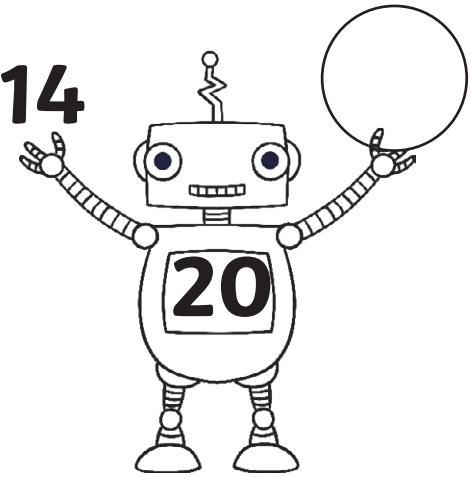


3

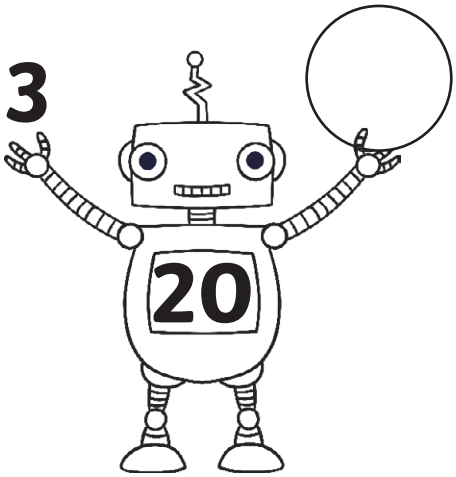


19

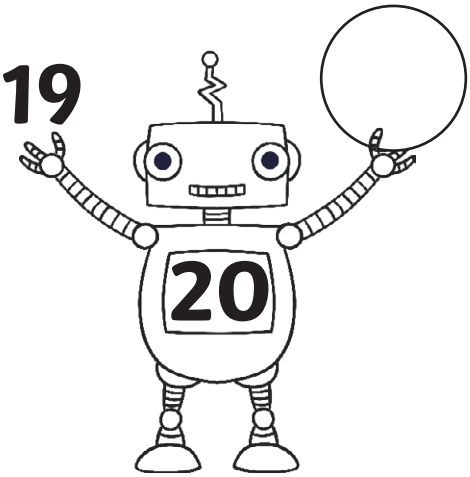


6

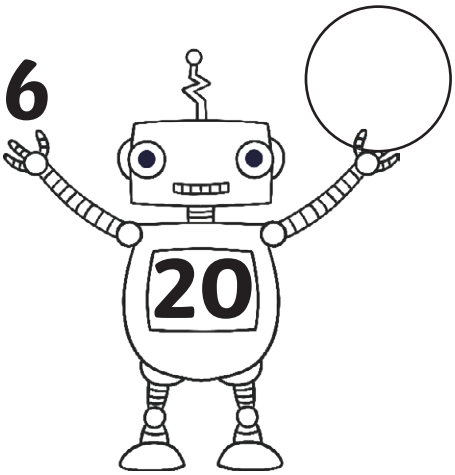


16

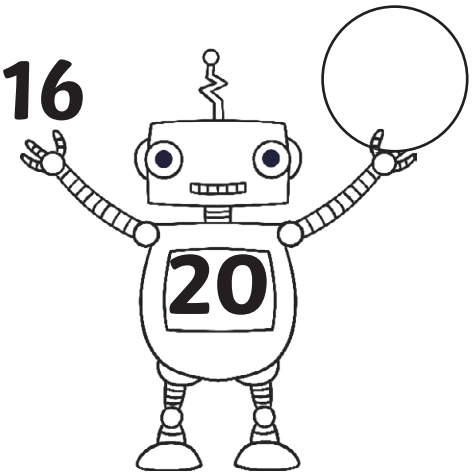


8

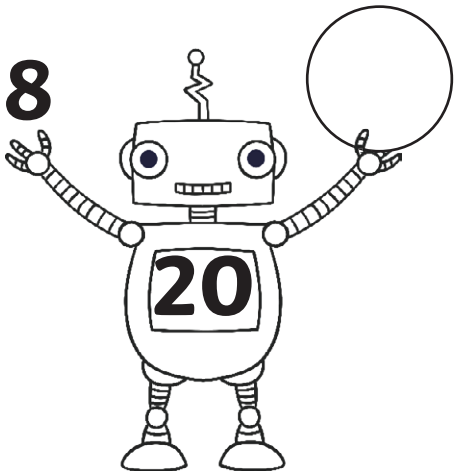


twinkl Quality Standard Approved
Proudly Teacher Created



Subtract the stress, multiply the fun — try our Maths App!
twinkl.co.uk/apps/maths
MATHS APP

# Number Bonds **Answers**

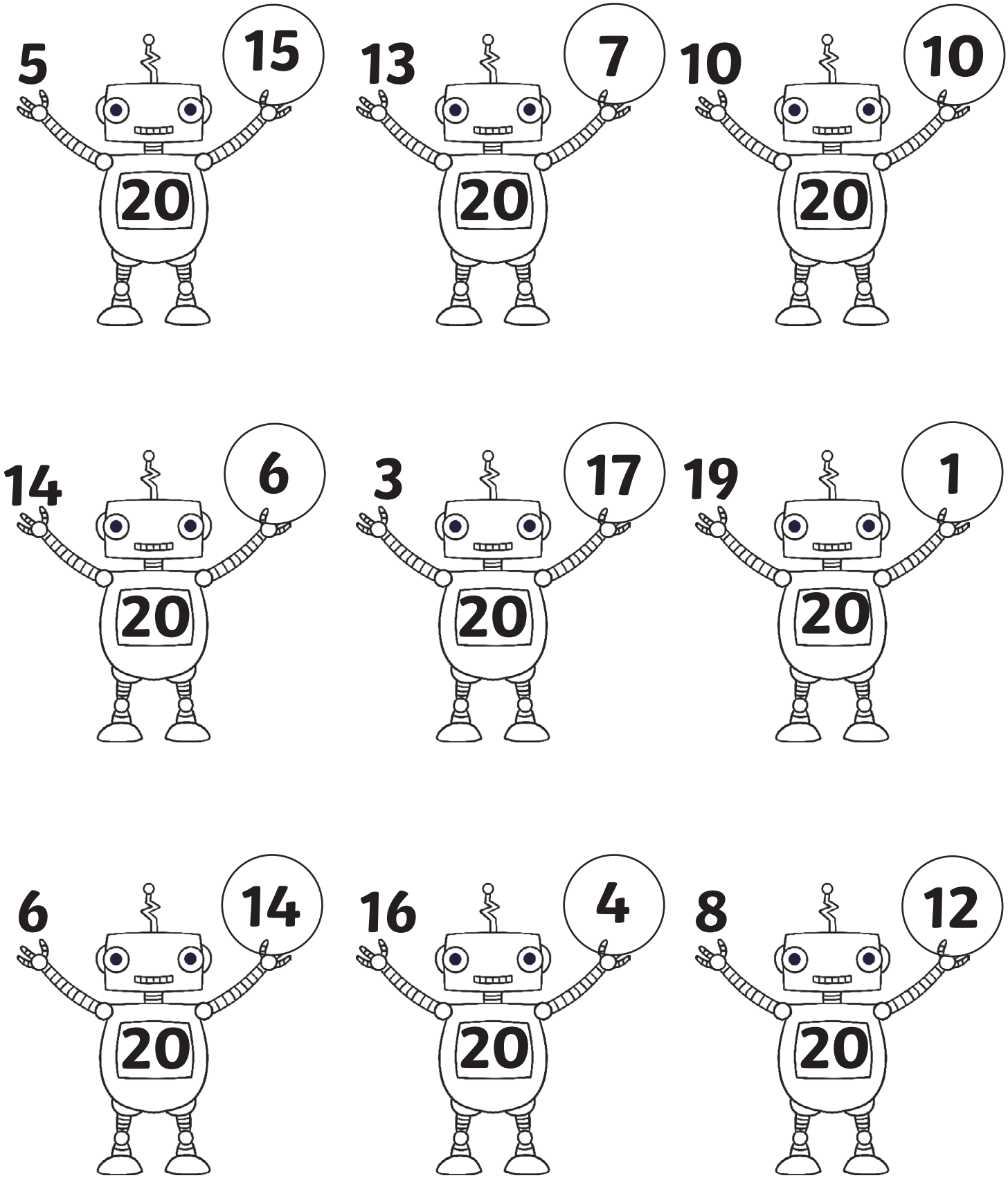




twinkl Quality Standard Approved
Proudly Teacher Created
Subtract the stress, multiply the fun — try our Maths App!
twinkl.co.uk/apps/maths
MATHS APP